junior tech challenge

The practical side of science and tech

READY, SET, ROLL!

2024-2025 EDITION

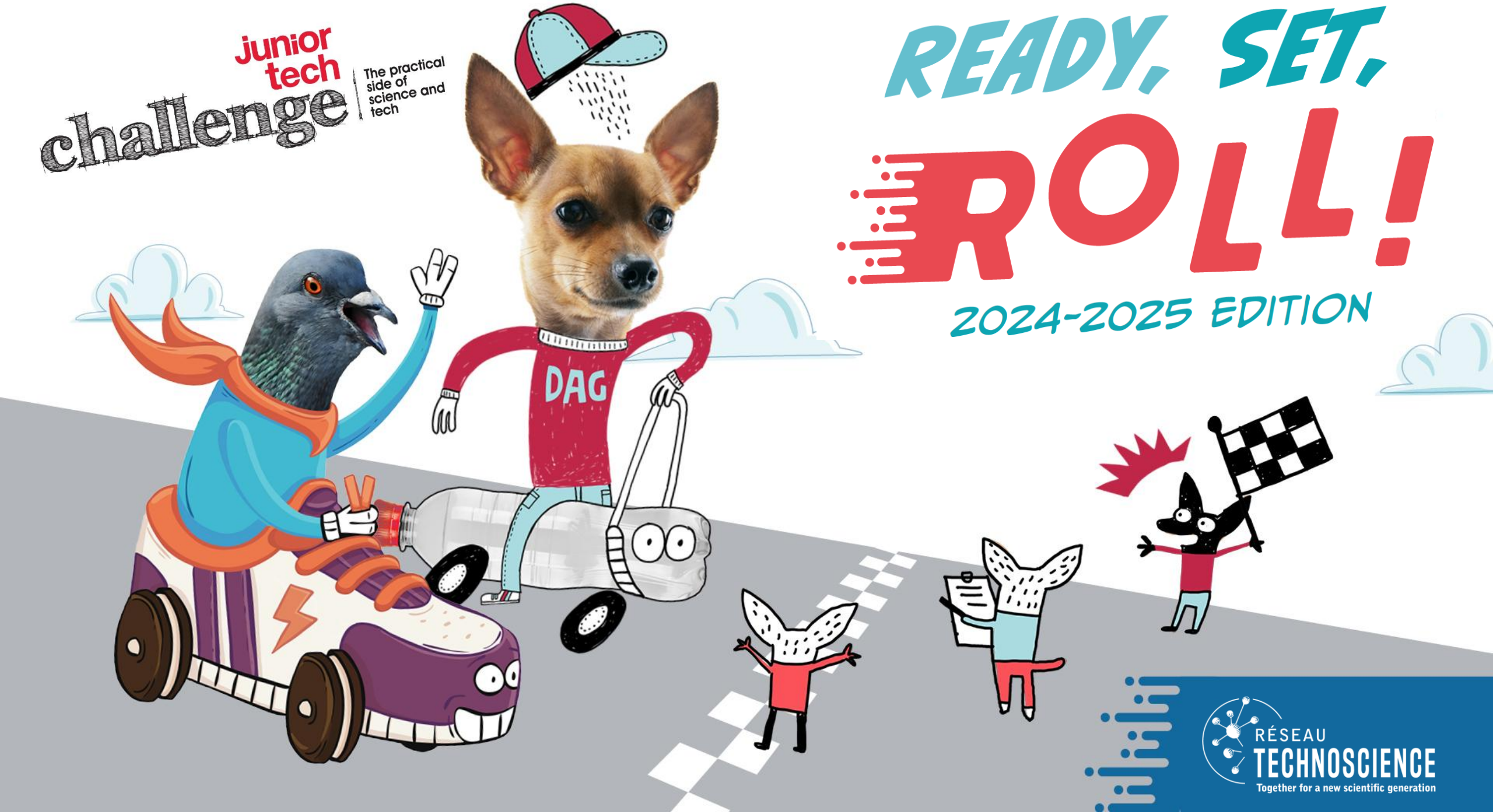

RÉSEAU TECHNOSCIENCE

Together for a new scientific generation

Setting the Stage

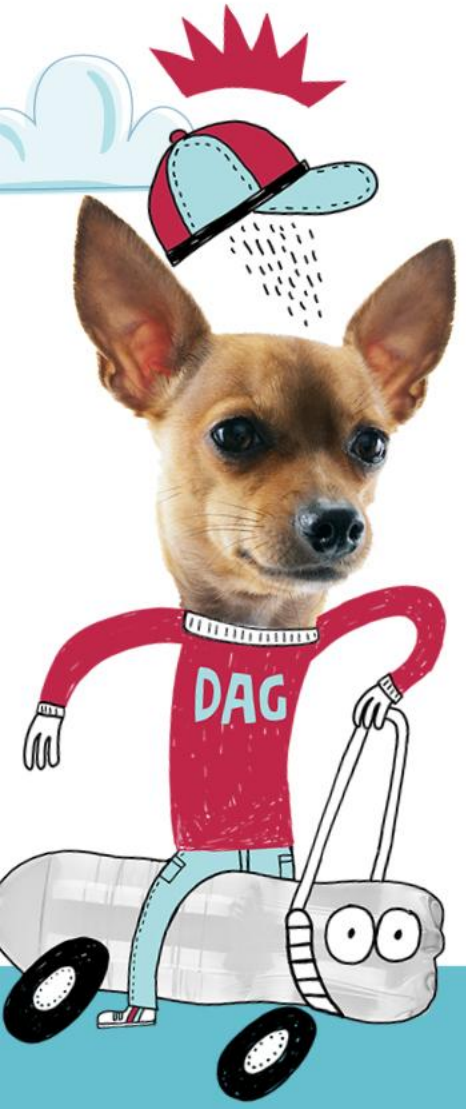

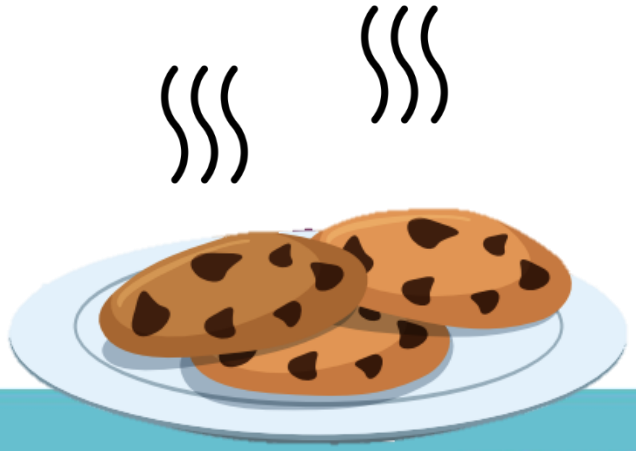

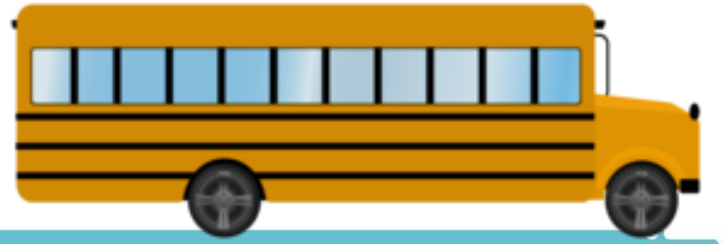

Oh, no! I heard you and your friend just missed the school bus! What are you going to do with all those freshly baked, chewy, delicious cookies?

défi apprenti génie

Setting the Stage

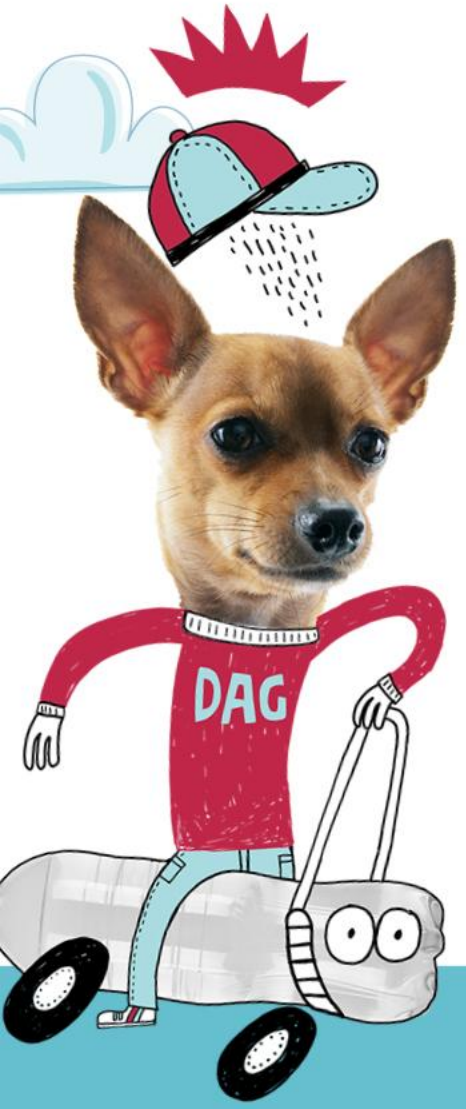

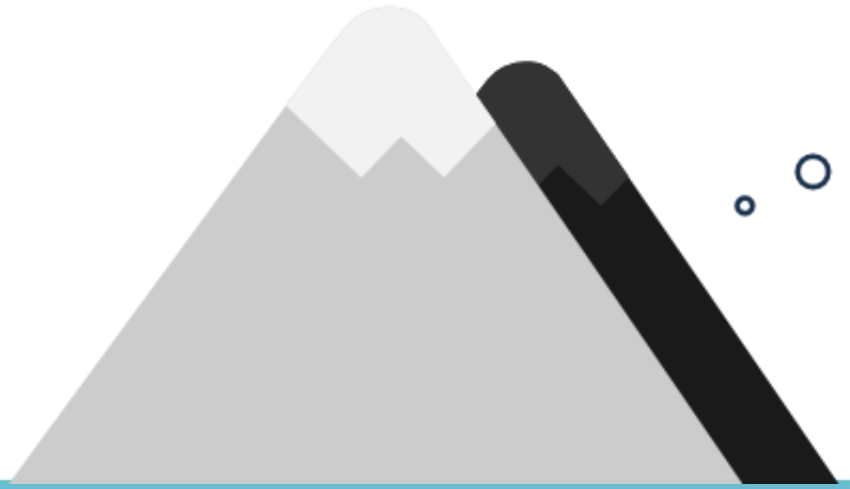

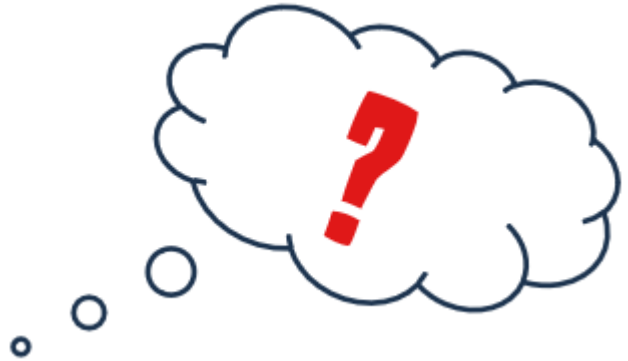

If I remember correctly… you live at the top of a hill, right? I might have an idea for you!

Setting the Stage

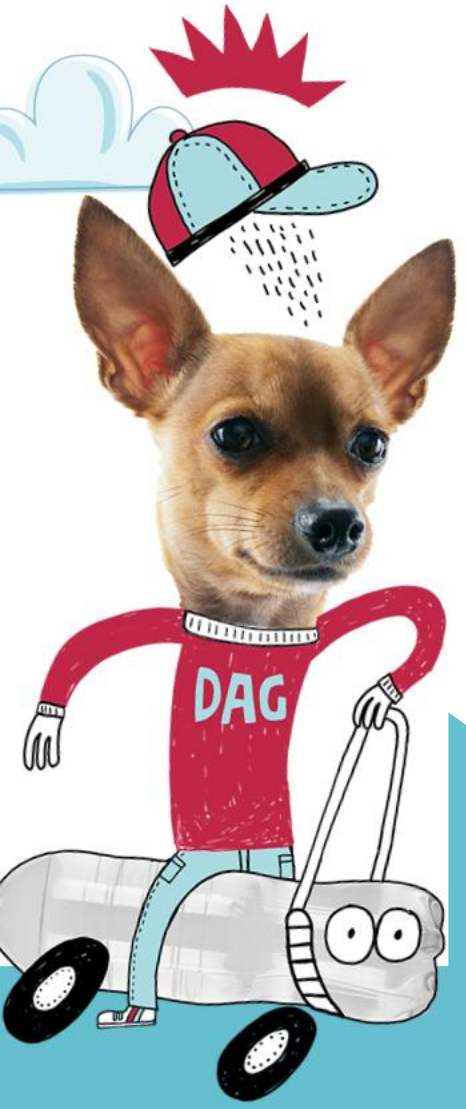

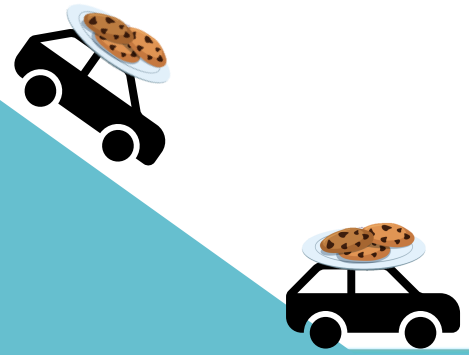

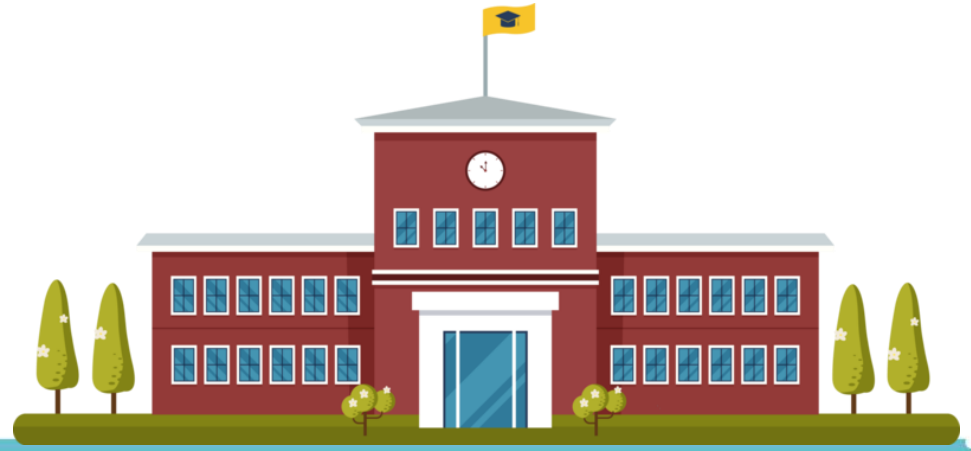

How would you feel about building a rolling prototype that will travel downhill and stop right at the door of one of the three main entrances of your school?

défi apprenti génie

Setting the Stage

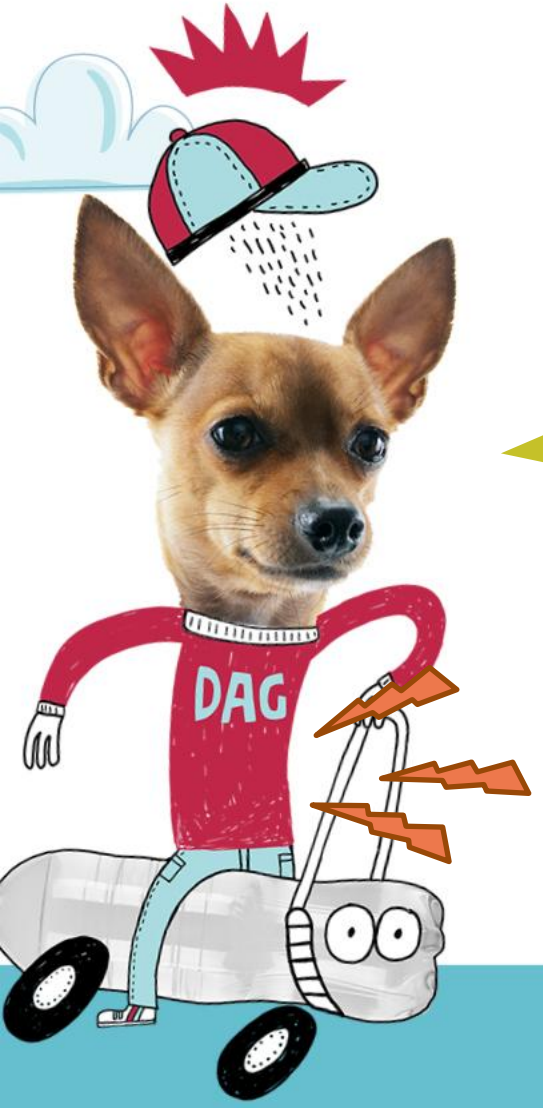

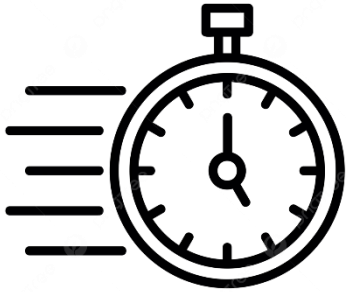

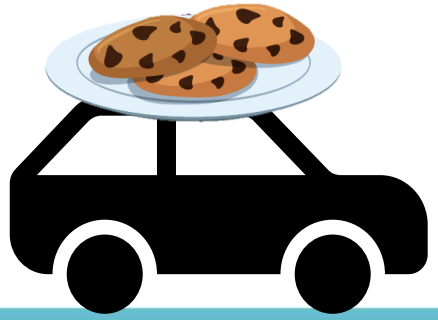

Your classmates and your teacher are counting on you to deliver your cookies in time for recess! And I'm counting on you too, because I also might be hungry by then!

READY, SET, ROLL!

2024-2025 EDITION

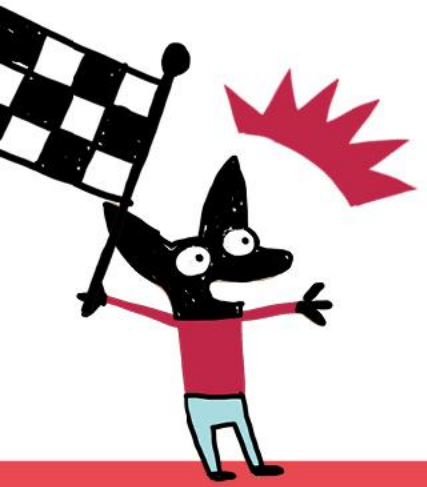

To design a prototype of a vehicle that will go down an inclined plane and stop as close to a target as possible.

Summary* of Rules - Construction

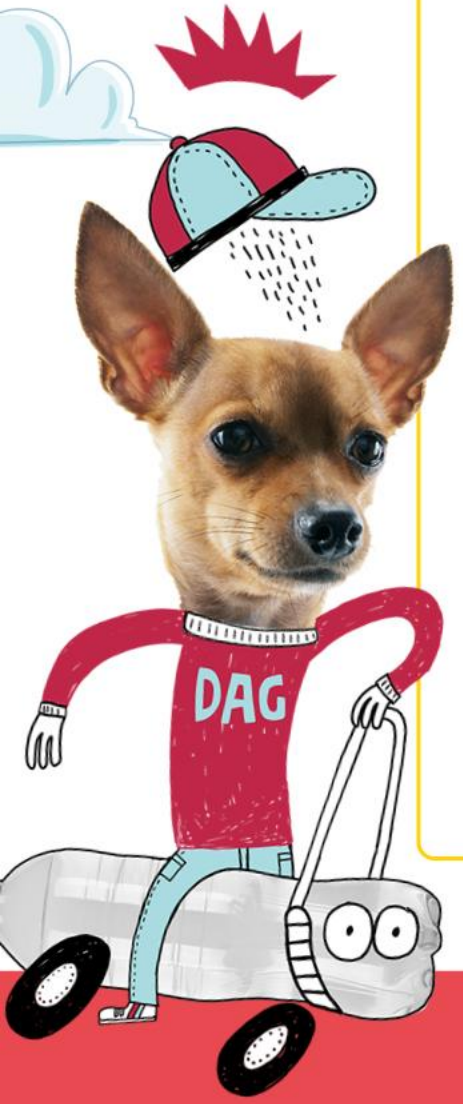

2.1 The maximum dimensions of the prototype are 50 cm x 50 cm at all times.

2.2 The chassis of the prototype must be designed using a cardboard container or a plastic bottle.

2.3 The wheels and axles must be made only of common, everyday circular objects.

2.5

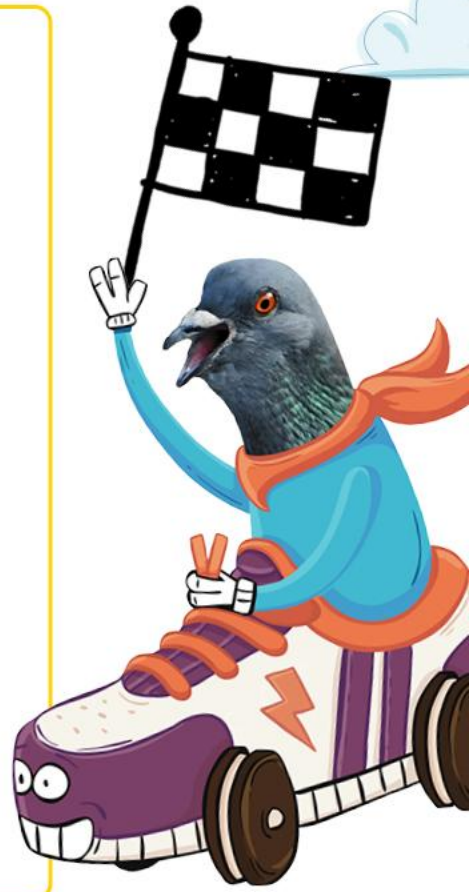

Only the wheels may touch the ground or the inclined plane.

**WARNING: This presentation mentions only some of the rules. Consult the website for the complete list!*

Summary* of Rules - Competition

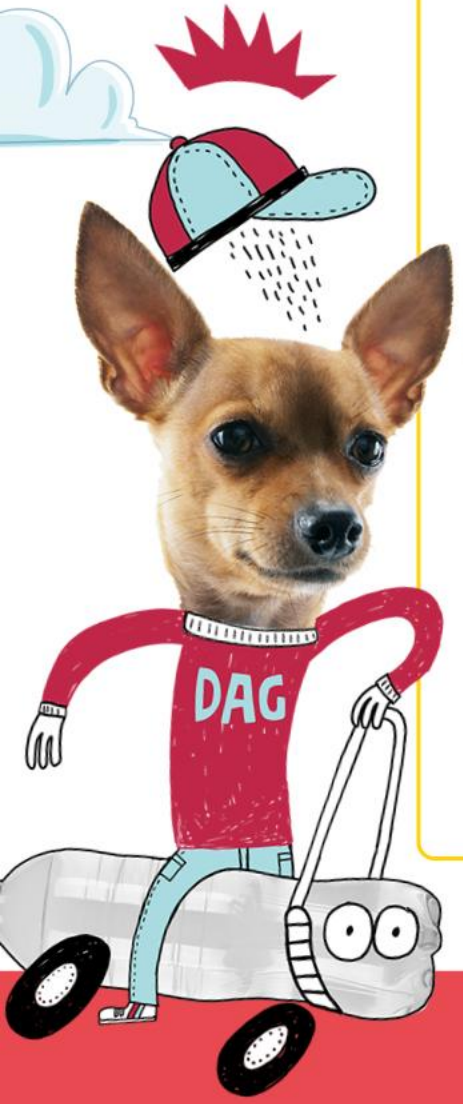

3.1 Prototypes and all their components must be inspected before the competition.

3.3 The competition consists of two rounds. The team must reach a different target for each of the two rounds.

3.5 In each round, teams have 30 seconds to set up their prototype anywhere on the inclined plane.

3.7

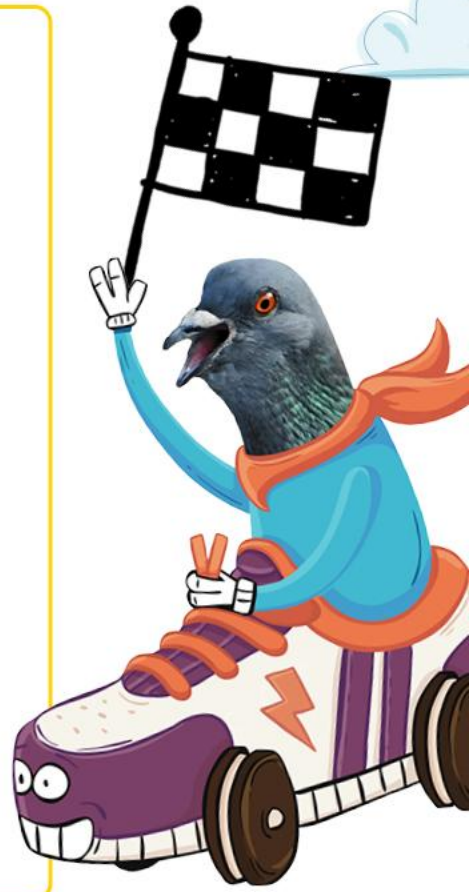

At the starting signal, the team must **release** the prototype. Pushing is prohibited.

**WARNING: This presentation mentions only some of the rules. Consult the website for the complete list!*

INCLINED PLANE

The inclined plane will be made of a board (150 cm long x 50 cm wide) resting on two cardboard boxes.

Top view

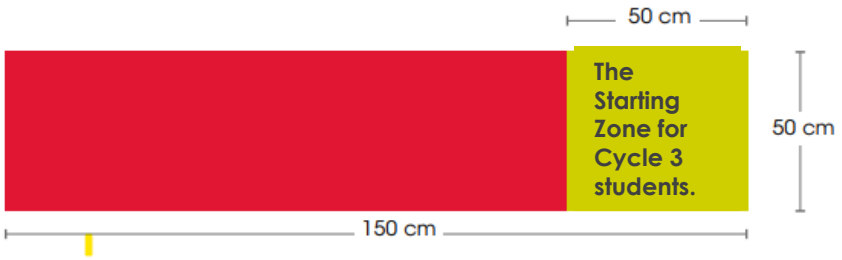

Side view

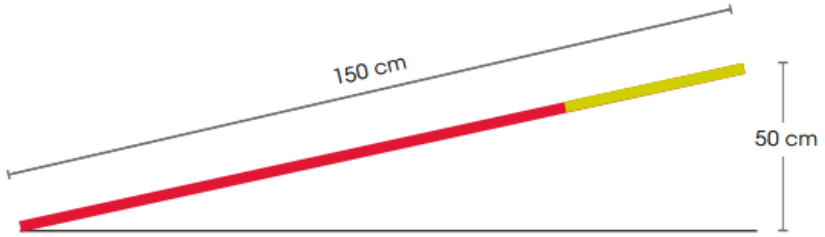

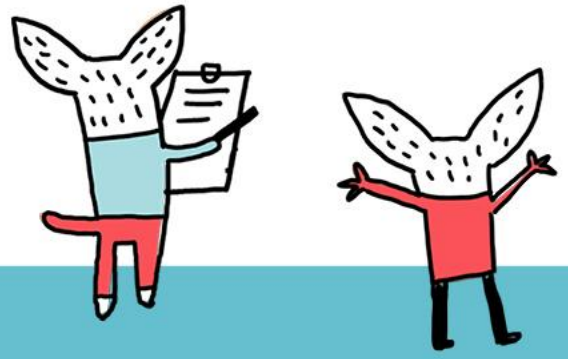

défi apprenti génie

THE TARGETS

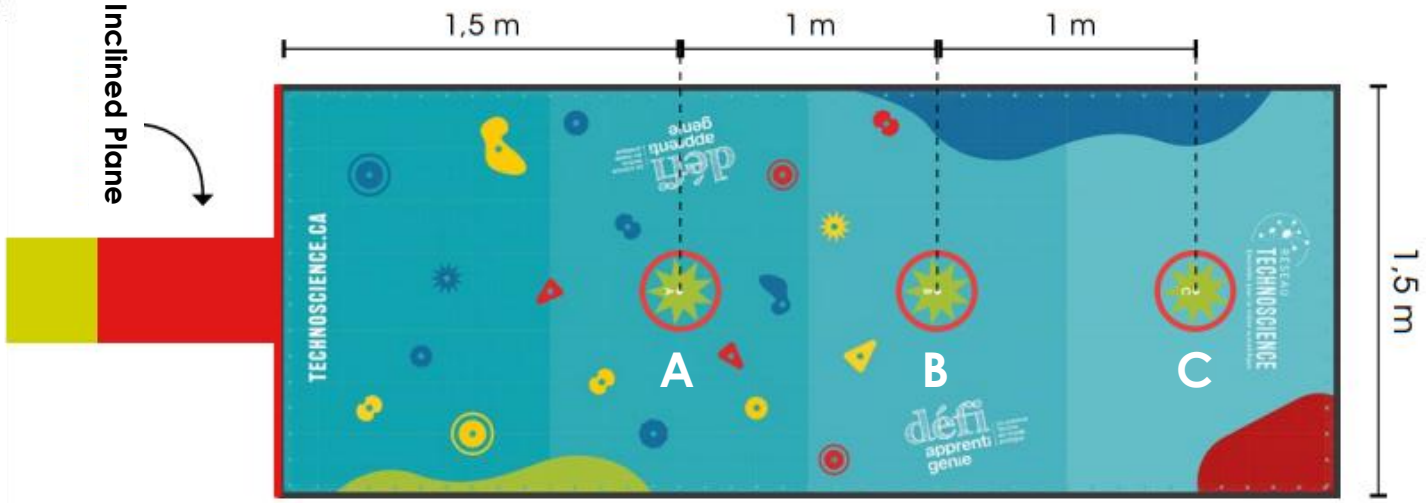

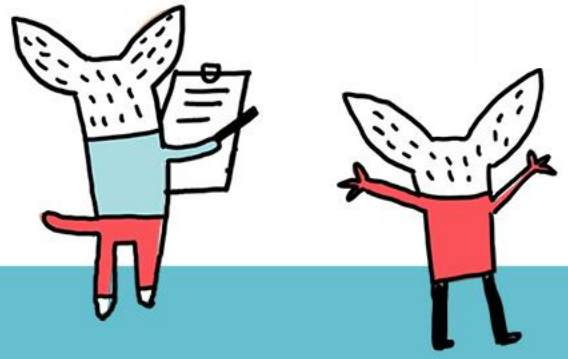

The targets will be positioned on the ground. The first target (A) will be 1.5 m from the inclined plane, followed by the other targets (B and C) which will be 1 m apart.

Scoring

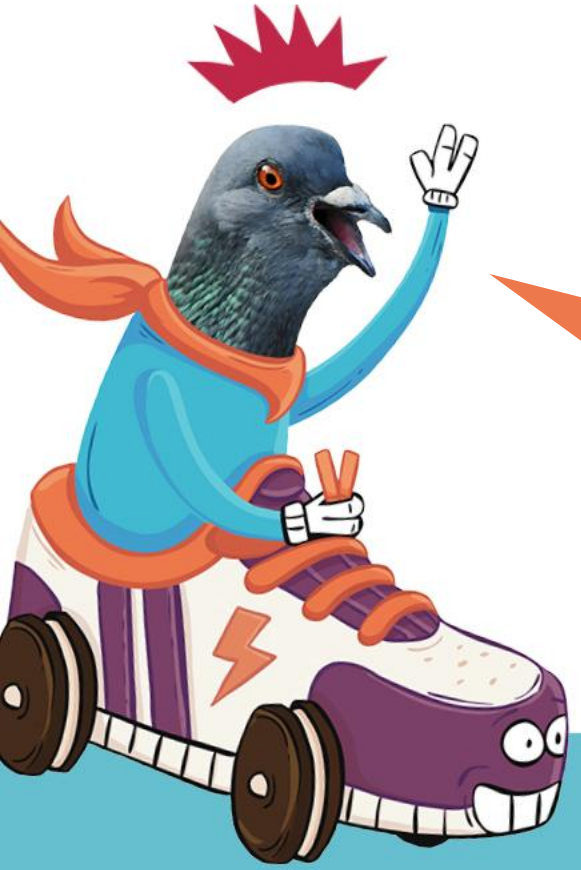

Scoring for each round is calculated as follows:

$$100 - d$$

d: distance (in cm) between the center of the target and the ground contact of the wheel closest to the target.

The team with the most points after both rounds will be the winner!

défi apprenti génie

Setting the Stage

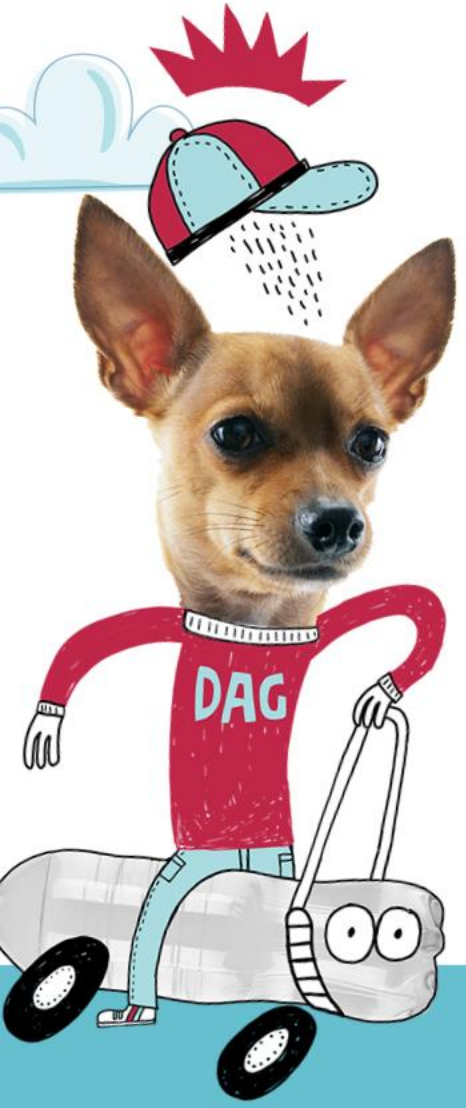

You now have everything you need to complete the Junior Tech Challenge!

Good luck and…

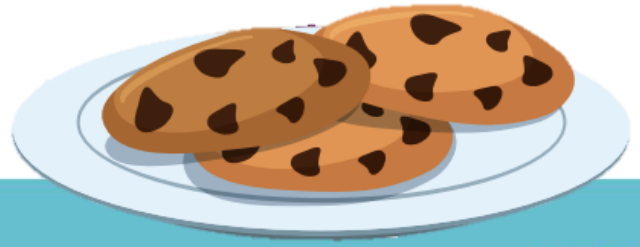

défi apprenti génie

La science techno en mode pratique

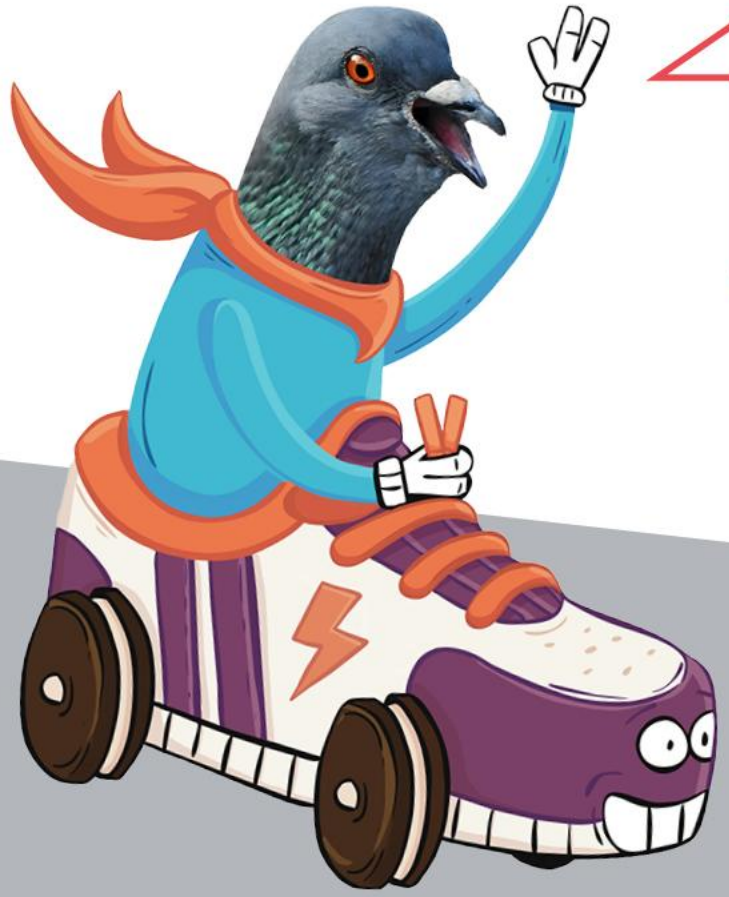

Enjoy the challenge!

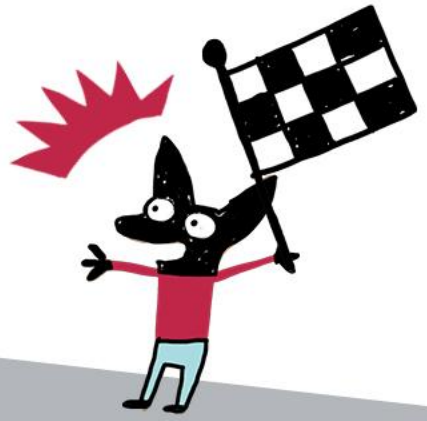

TECHNOSCIENCE.CA

RÉSEAU TECHNOSCIENCE

Ensemble pour la relève scientifique